K-PREP

Sample Items

2012

Mathematics Grade 6

Kentucky Department of Education – February 2012

1

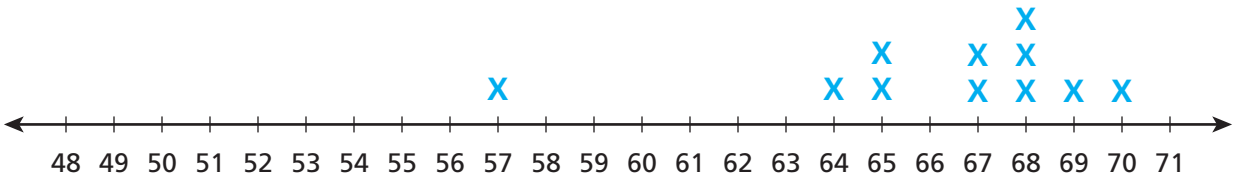

Coach Wendell recorded the number of football players at training camp each day for several days on the dot plot below.

Number of Football Players Each Training Camp Day

Each X represents 1 day.

Part A What is the difference between the interquartile range and the range of the data? Show your work or explain your thinking.

Part B Explain how the answer you gave in **part A** would be affected if you deleted the lowest data point.

Do not write outside this box.

2

A package of six construction toys costs $14.94, not including tax. If purchased separately, each truck is $2.99, not including tax. What is the difference in the unit rate and the individual rate? Show your work or explain your thinking.

Do not write outside this box.

3

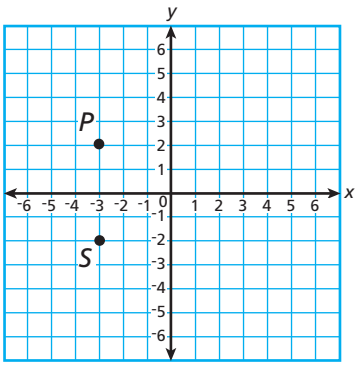

A coordinate plane with points P and S is shown below.

Part A Plot point Q so that it is a reflection of point P across the y-axis. What are the coordinates of point Q? Explain your thinking.

Part B The coordinates of point S are $(^{-}3, {}^{-}2)$. Explain how point S is related to point P.

Part C Point R is plotted on the coordinate graph so that line segments SR and PQ are a reflection of each other. What would have to be the coordinates of point R? Explain your thinking.

Mathematics

Do not write outside this box.